© 2020 Kuta Software LLC. All rights reserved.

HOMEWORK: Volume

CYLINDERS: Find the volume of each. Leave your answer in terms of pi and as a decimal rounded to the hundredths place.

1)

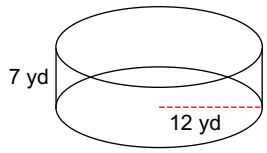

2)

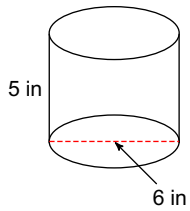

SPHERES: Find the volume of each. Leave your answer in terms of pi and as a decimal rounded to the hundredths place.

3)

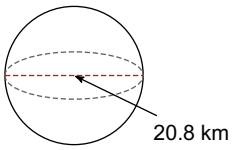

4)

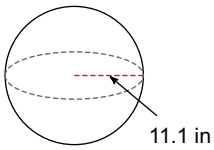

CONES: Find the volume of each. Leave your answer in terms of pi and as a decimal rounded to the hundredths place.

5)

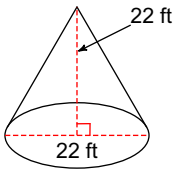

6)

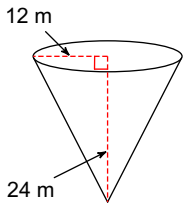

PYRAMID: Find the volume of each. Round your answers to the nearest hundredth.

7)

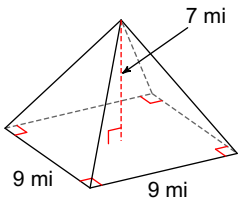

8)

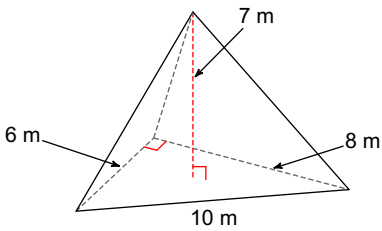

© 2020 Kuta Software LLC. All rights reserved. Made with Infinite Geometry.